Name _____

**Toy Factory**
Comparisons
*Practice 2*

**Directions:**
- Draw pictures to show each number.
- Write the correct comparison symbol in each box.

| < is less than | = is equal to | > is greater than |
|---|---|---|

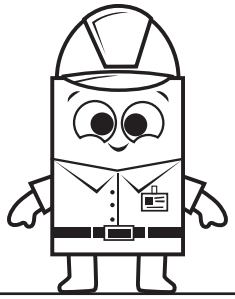

| | | |
|---|---|---|
| ♥♥♥♥♥ ♥♥♥♥♥ ♥♥♥♥♥ 15 | > | 7 ♥♥♥♥♥ ♥♥ |
| 14 | | 6 |
| 8 | | 9 |
| 17 | | 17 |
| 7 | | 12 |
| 15 | | 19 |



© 2020 Age of Learning, Inc. All rights reserved. Do not remove or alter this legal notice.
This printable may be reproduced for home or educational, noncommercial purposes only.